SIMPLE SCIENCE

Sunflower Anatomy

Answer Key

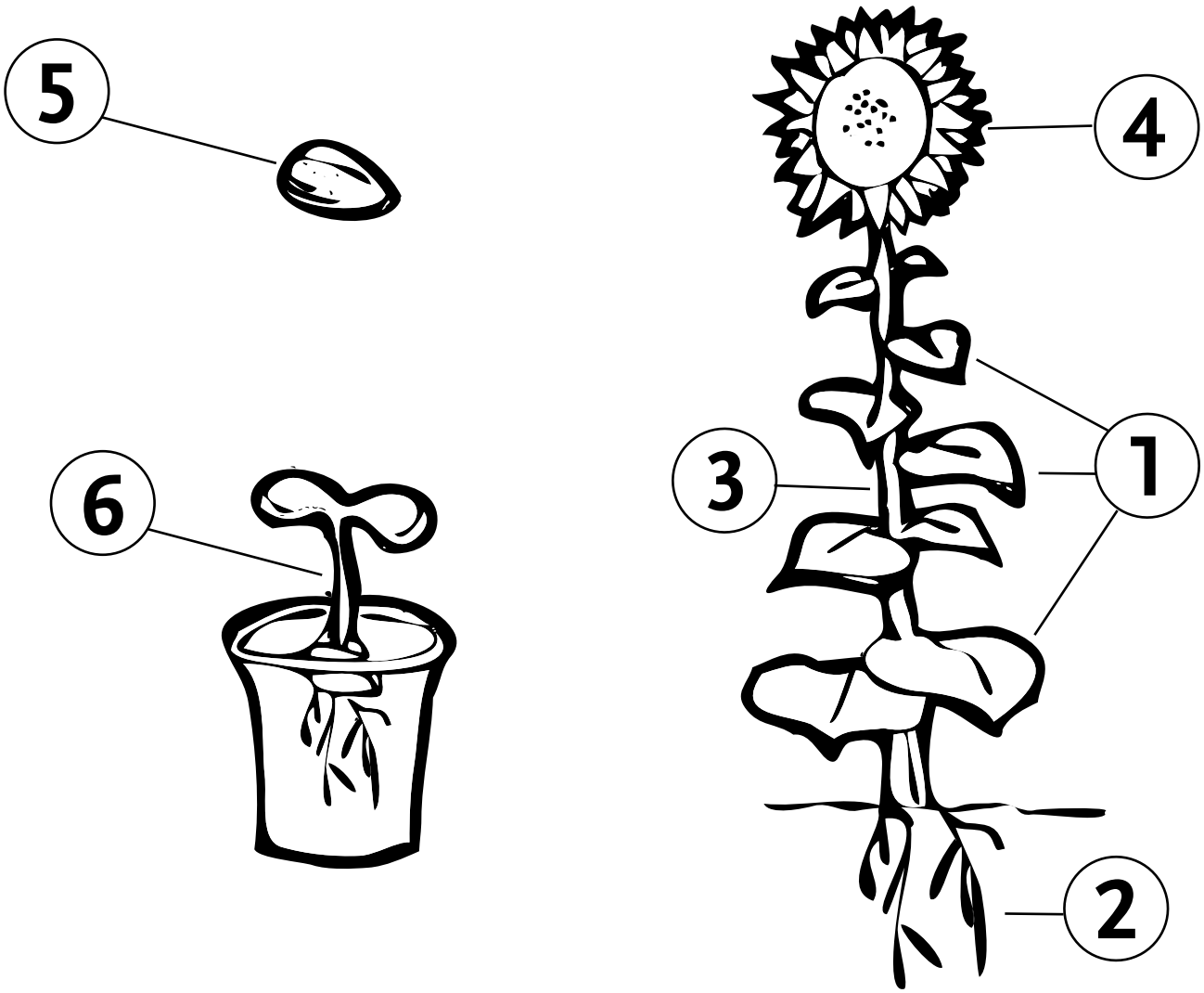

Can you match the words on this page to the correct parts of a sunflower?
All you have to do is 1. Write the correct number inside each circle,
and 2. Fill in the blank below the picture.

1 leaves 2 roots 3 stem 4 flower
5 seed 6 sprout

This plant is a **sunflower**.

CELEBRATE PLANET EARTH

SIMPLE SCIENCE

Sunflower Anatomy

Name _____

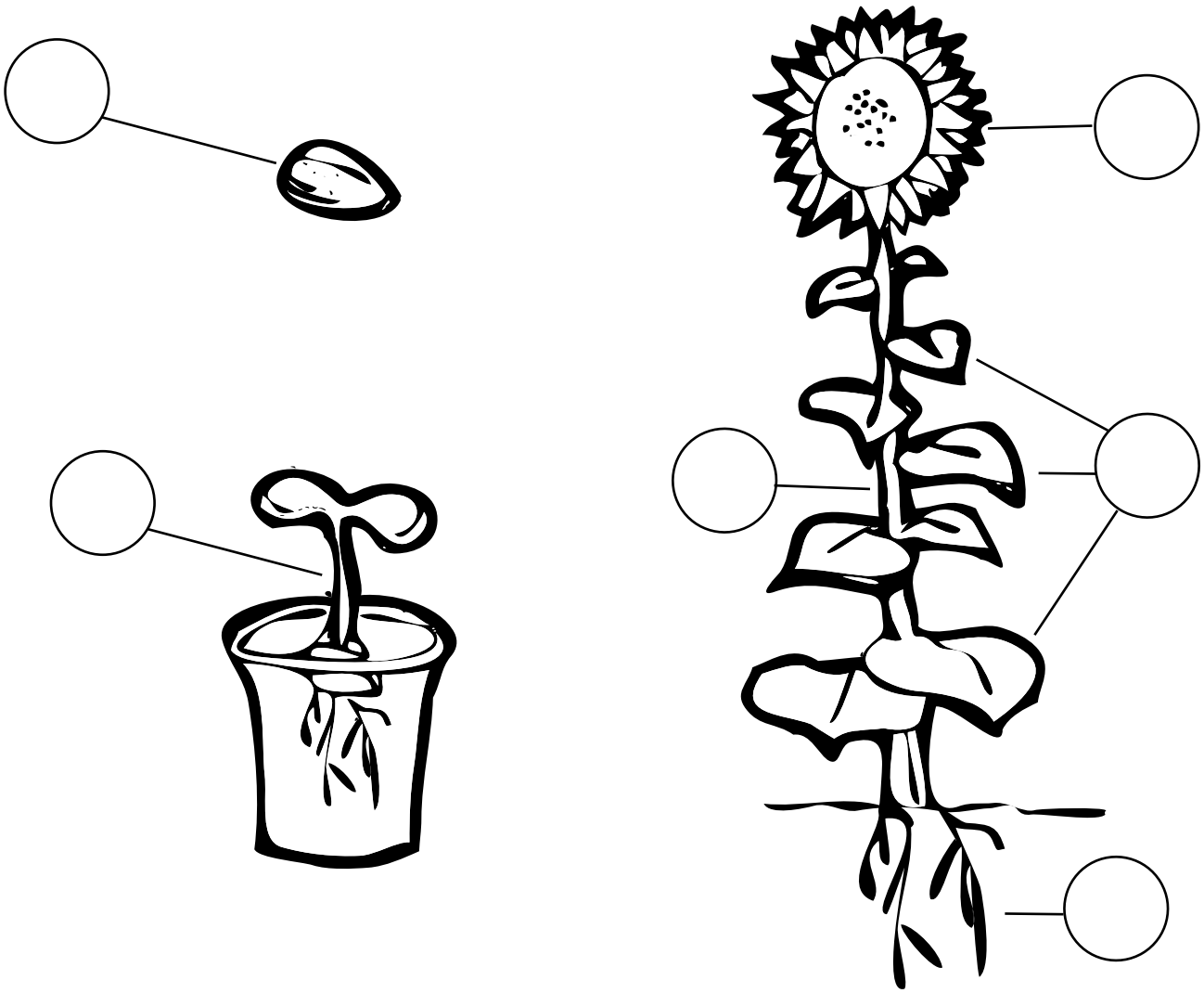

Can you match the words on this page to the correct parts of a sunflower?
All you have to do is 1. Write the correct number inside each circle,
and 2. Fill in the blank below the picture.

1 leaves 2 roots 3 stem 4 flower
5 seed 6 sprout

This plant is a _____.

CELEBRATE PLANET EARTH